Home Study Learning.

This page of links and ideas is to support you during this time when we are having to stay at home.

Additional to these ideas there will always be regular reading, the homework set by teachers and the use of **Times Table Rockstars** to keep you busy.

If we close teachers will also be posting daily tasks on the website to help you focus on your learning while at home.

Useful websites for online learning activities:

Year 3, 4, 5, 6 Resource Packs from Twinkl-

https://www.twinkl.co.uk/resources/wellbeing-parents/school-closures-category-free-resources-parents/school-closures-free-resources-parents

Classroom Secrets Resource Pack-

https://classroomsecrets.co.uk/free-home-learning-packs/

BBC Bitesize

https://www.bbc.co.uk/bitesize/levels/zbr9wmn

ICT maths and literacy games

https://www.ictgames.com/mobilePage/literacy.html

Myths and Legends—online stories

http://myths.e2bn.org/about/

Pobble 365—Pictures for inspiring writing.

http://www.pobble365.com/

KS 2 Home Learning Pack

https://www.tts-group.co.uk/home+learning+activities.html

E-Learning for Kids

https://en.e-learningforkids.org/math/

Don't forget the learning opportunities that can come from simple activities such as;

- Cooking and baking
- Playing board games
- Dominoes
- Drawing and painting
- Sudoku, crosswords and wordsearches
- Jigsaw puzzles
- Construction kits, lego and model making
- Growing flowers or vegetables- keeping a plant diary
- Keep a scrap book
- A garden bird watch

Children have access to e-books through :

https://shropshiresls.wheelers.co/

Username and password is in children's HomeLink Book.

Please look on the website for further learning activity ideas and updates from teachers!

Home Learning: To read and interpret graphs with accuracy.

We are going to move onto a different style of questions and problems related to line graphs. Think back to how you found your answers for the past two days. Read carefully!

Task 1...

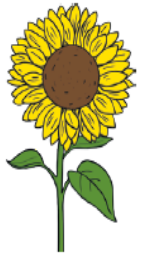

Sunflowers

Remember to read the questions carefully!

Sunflower Line Chart

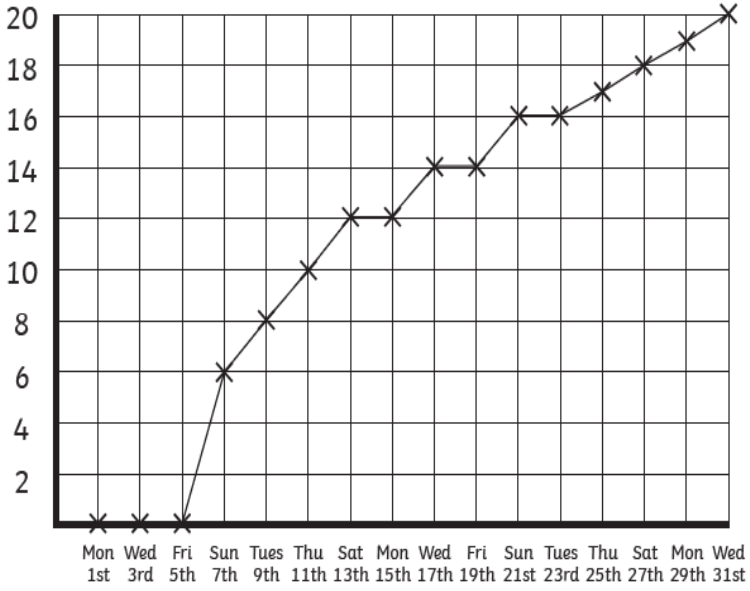

Here is a line graph showing a sunflower's growth.

Its height was measured every two days.

Questions

1. How many days did the plant take to grow to 18cm?
2. What is the height difference between Friday 19th and Thursday 25th?
3. Why is there no measurement in the first week?
4. What is the height of the plant on these days:

   a) Thursday 11th
   b) Friday 19th
   c) Monday 29th

Task 2... Jerry

Remember to explain your choices!

Line Graphs

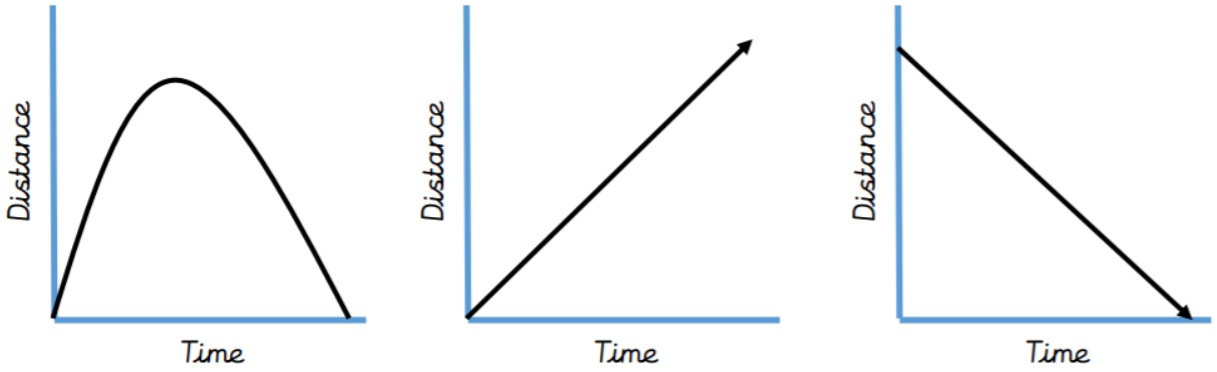

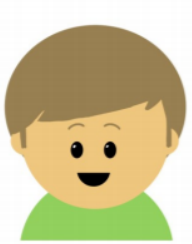

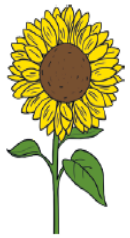

Jerry is trying to match these distance/time line graphs to the correct description. Can you help him, and convince him why you have matched each pair?

This graph shows Millie's journey home from her Grandma's house on Sunday.

This graph shows Millie's journey to her Grandma's house on Saturday.

This graph shows Marlon's trip to the shop and back.

Sunflower Line Chart

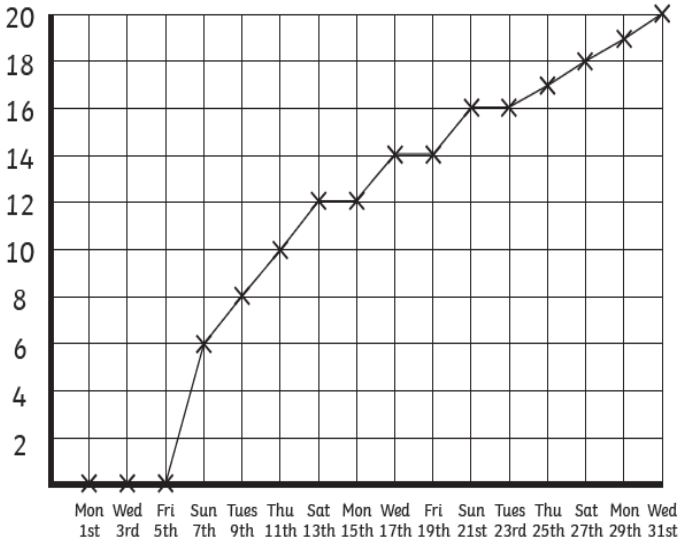

Here is a line graph showing a sunflower's growth.

Its height was measured every two days.

Answers

1. 21 days
2. 3cm
3. The plant has yet to grow above ground.
4. a) 10cm
   b) 14cm
   c) 19cm

Line Graphs

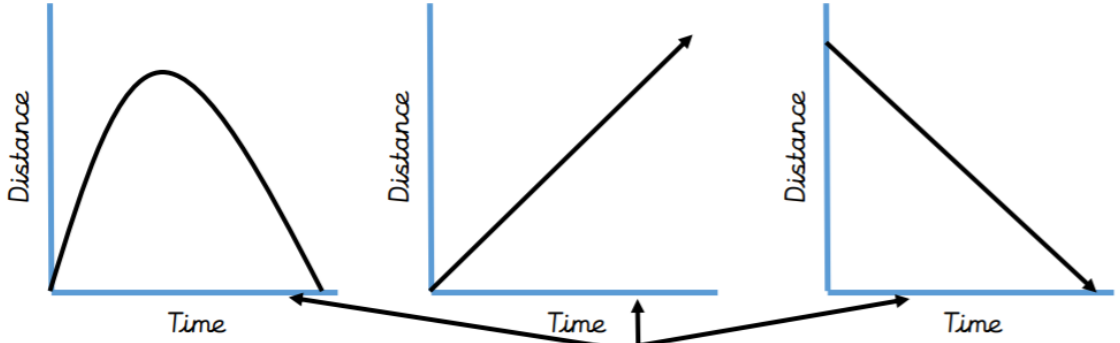

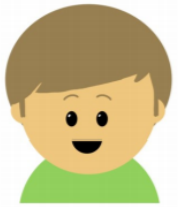

Jerry is trying to match these distance/time line graphs to the correct description. Can you help him, and convince him why you have matched each pair?

This graph shows Millie's journey home from her Grandma's house on Sunday.

This graph shows Millie's journey to her Grandma's house on Saturday.

This graph shows Marlon's trip to the shop and back.

English Starter

Task:	Monday	Tuesday	Wednesday	Thursday	Friday
Underline all the pronouns.			They finished the test and handed it in.		
Write a question beginning with these words:			How many		
Rewrite the sentences, correcting the punctuation.			I went to the park with Alfie who is in my class and (we played) on the swings first.		
Write the correct plural of these singular words:			A child, four		

English Starter

Task:	Monday	Tuesday	Wednesday	Thursday	Friday
Underline all the pronouns.			They finished the test and handed it in.		
Write a question beginning with these words:			How many ..... e.g. apples are there? The question must make sense and end with a question mark.		
Rewrite the sentences, correcting the punctuation.			I went to the park with Alfie (who is in my class) and we played on the swings first.		
Write the correct plural of these singular words:			A child, four children		

Wednesday's English for Year 6

L.O: To write a letter to a Member of Parliament.

Try to include: a semi-colon, a variety of conjunctions and punctuation.

Today, I would like you to write a letter to an MP about plastic pollution.

1* - Use the template for a guide on what to write.

2/3* - Remember to include:

Why you are writing?
Why it is an important issue?
What you think could happen in the future?
Who does the issue affect?
What you feel personally about the issue?
A closing paragraph (Remember to thank them for reading it).

Letter to Your MP

Use this template to write a formal letter to your MP about the use of plastics and the effect that they have on the environment.

Your address: _____

Date: _____

Dear _____

I am writing to you because _____

I hope to explain that _____

I feel it is very important that _____

If the situation continues as it is, _____

Furthermore, I feel that _____

Thank you for taking the time to read my letter and _____

Lastly, I would like to say that _____

Yours sincerely,

Today's other activity:

L.O: To consider my life and what I cannot live without.

At times, we can sometimes find ourselves overwhelmed with different emotions.

This lesson is a PSHE task. Create your own example for 'I cannot imagine life without...'

It is good to stop and think about all the good in our lives.

Speak to a member of your family or a few if you can... what do they think they cannot imagine life without?

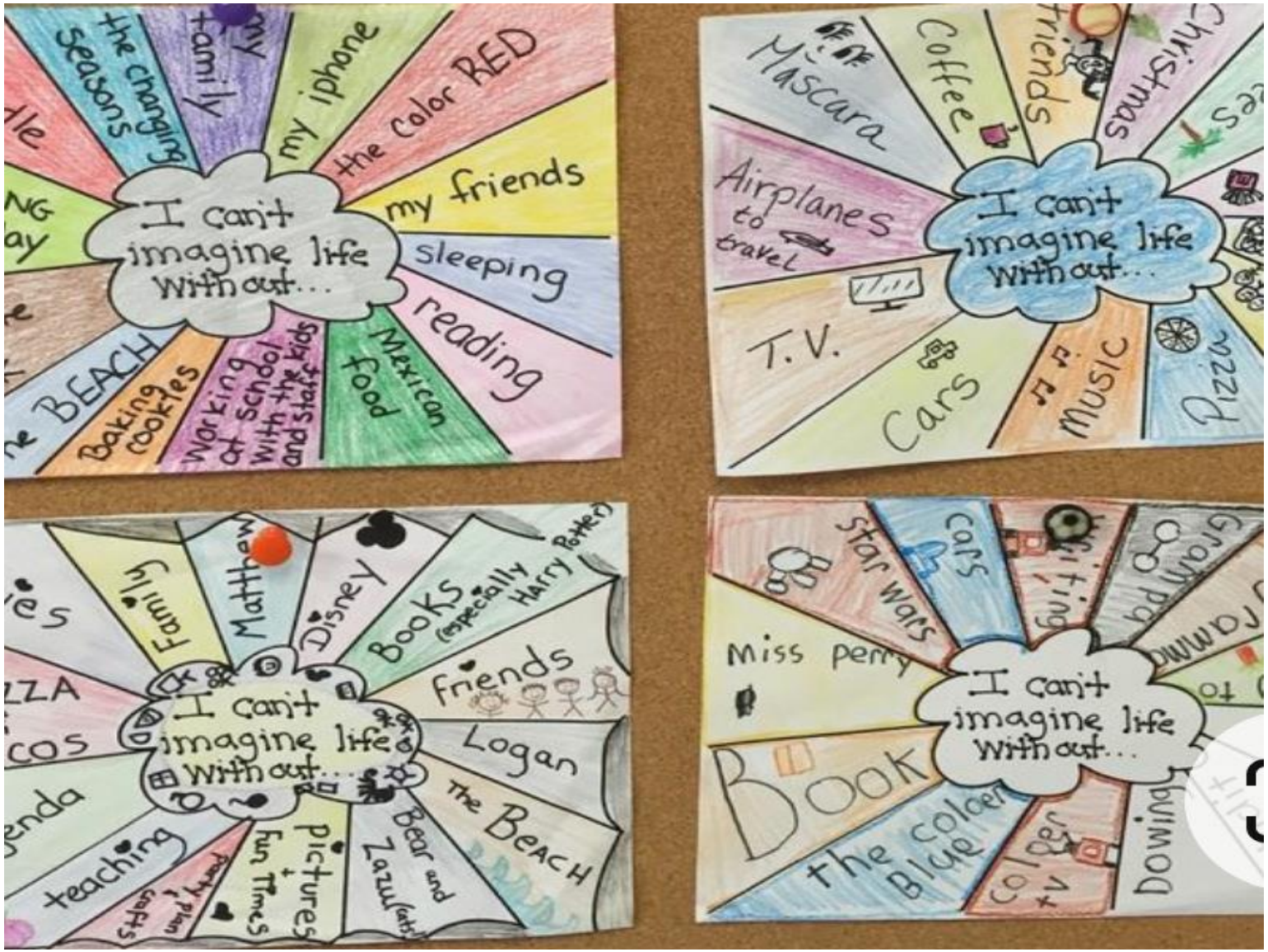