Tens and ones

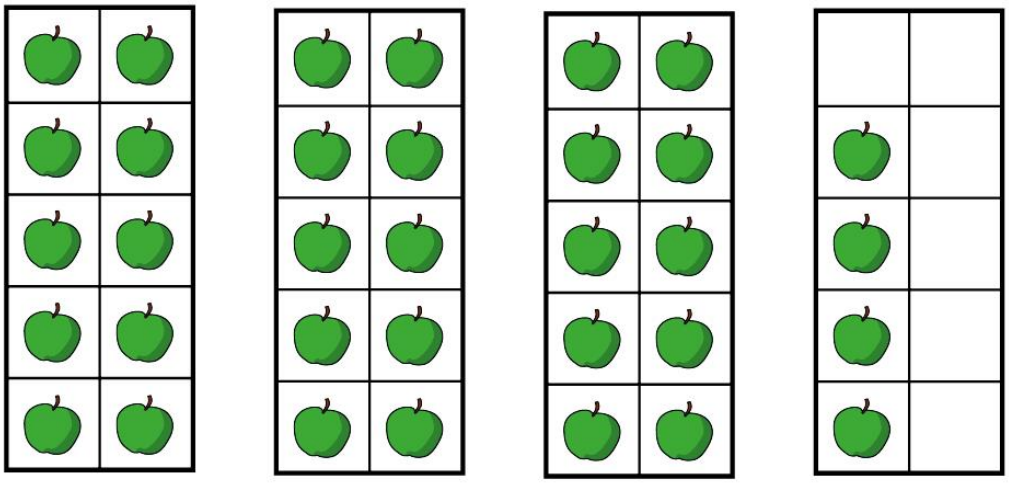

1 How many apples are there?

There are ☐ tens and ☐ ones.

There are ☐ apples.

© White Rose Maths 2019

2

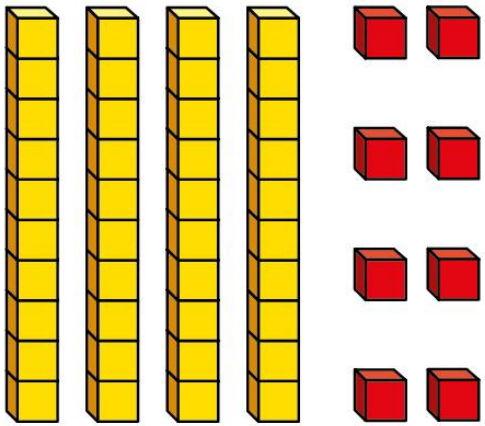

What number is shown?

There are ☐ tens and ☐ ones.

The number shown is ☐

© White Rose Maths 2019

3 Draw base 10 to show each number.

a) 23

b) 3 tens and 2 ones

© White Rose Maths 2019

4 Complete the number sentences.

a) 1 ten and 8 ones = ☐

b) ☐ = 2 tens and 5 ones

c) 41 = ☐ tens and ☐ one

d) 37 ones = ☐ tens and ☐ ones

e) 2 tens and 10 ones = ☐

© White Rose Maths 2019

5

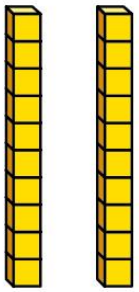

Eva and Jack are making the same number.

Eva's number has these tens.

Jack's number has nine ones.

What number are Eva and Jack making?

© White Rose Maths 2019