Count in 5s

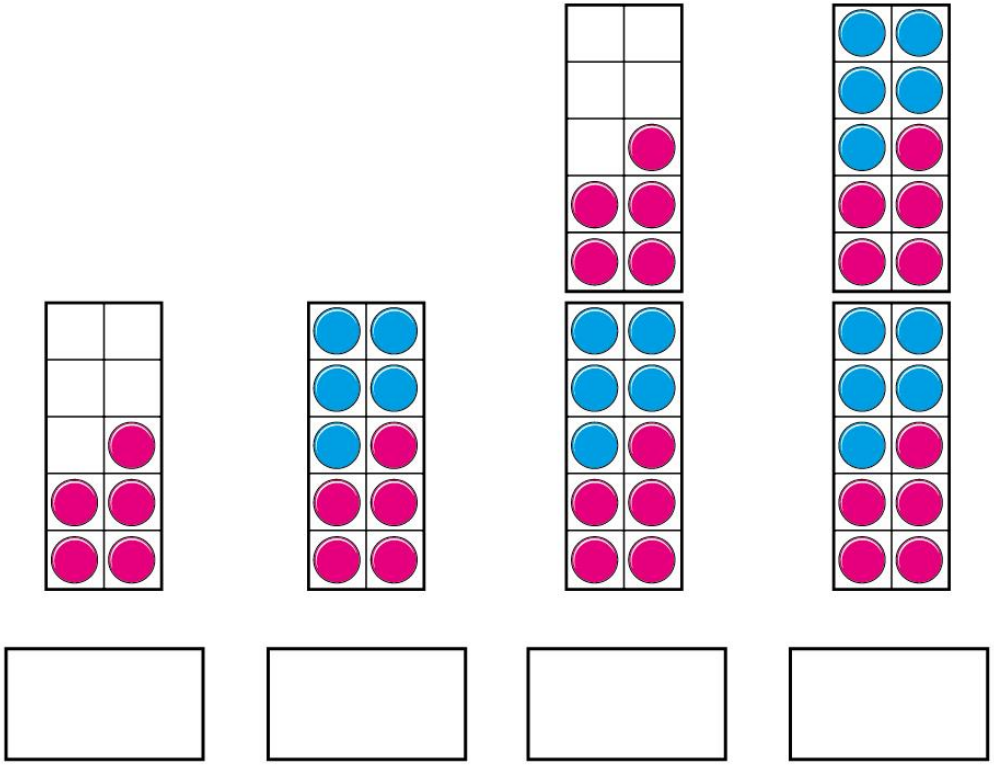

1 What are the numbers?

© White Rose Maths 2019

2

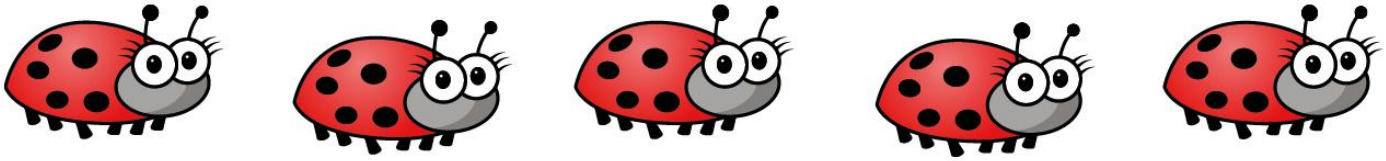

How many spots are there in total?

There are ☐ spots in total.

© White Rose Maths 2019

3

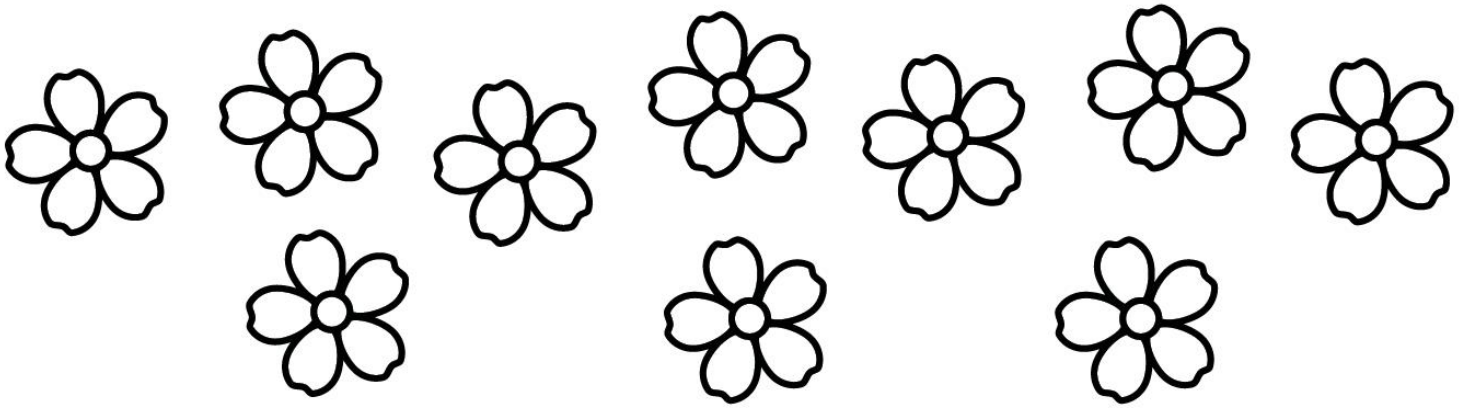

Colour 35 petals.

© White Rose Maths 2019

4 Fill in the missing numbers.

a)

0	5	10					

b)

50	45	40					

c)

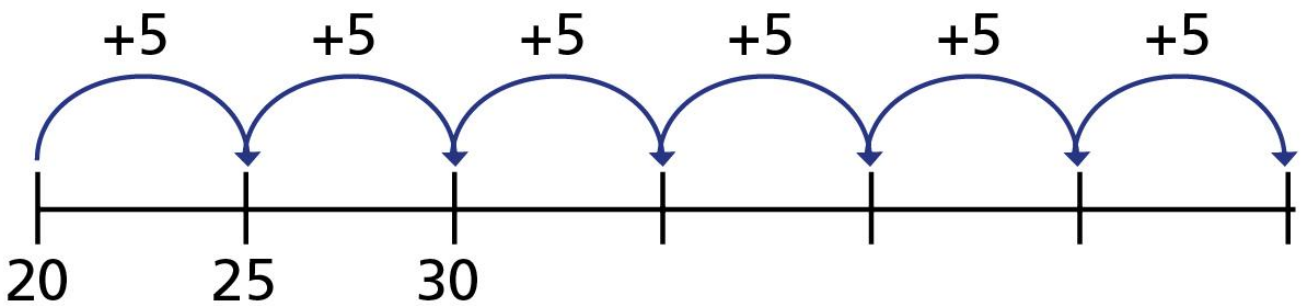

© White Rose Maths 2019

5 Mo counts up to 50 in 5s.

Eva counts up to 50 in 2s.

What numbers do they both say?

Can you spot a pattern?

© White Rose Maths 2019